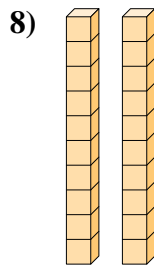
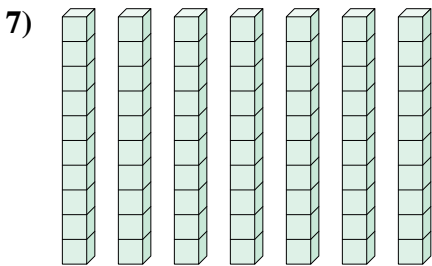
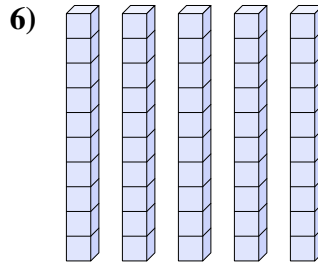
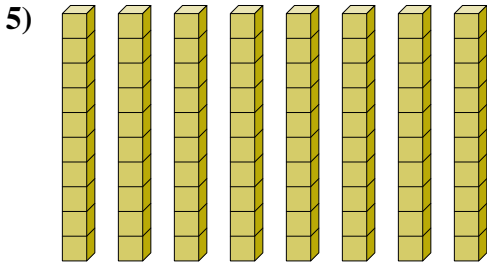
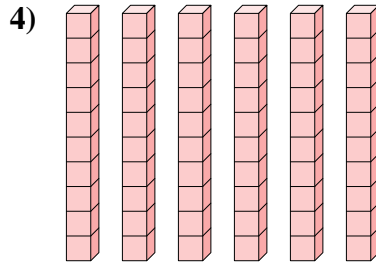


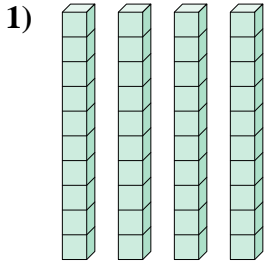




Determine the quantity of groups of ten. Then find the total number of smaller blocks.

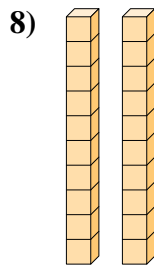
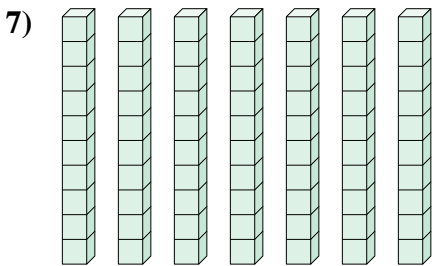
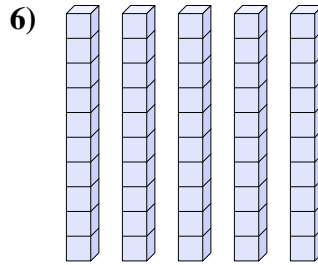
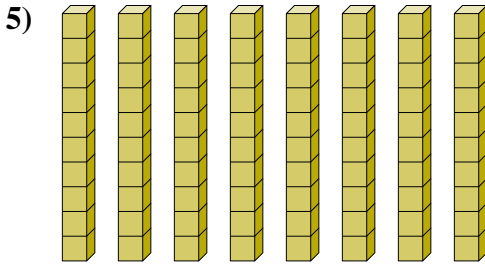
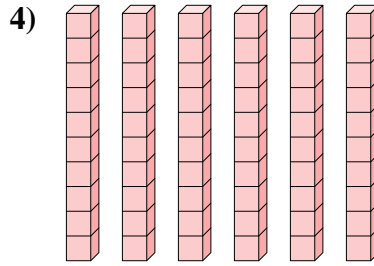


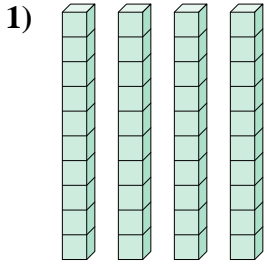
Answers



- 1. _____
- 2. _____
- 3. _____
- 4. _____
- 5. _____
- 6. _____
- 7. _____
- 8. _____



Determine the quantity of groups of ten. Then find the total number of smaller blocks.



Answers

1. 4 40

2. 3 30

3. 9 90

4. 6 60

5. 8 80

6. 5 50

7. 7 70

8. 2 20